Block Diagram Practice Problems

Problems:

Block Diagrams

1.

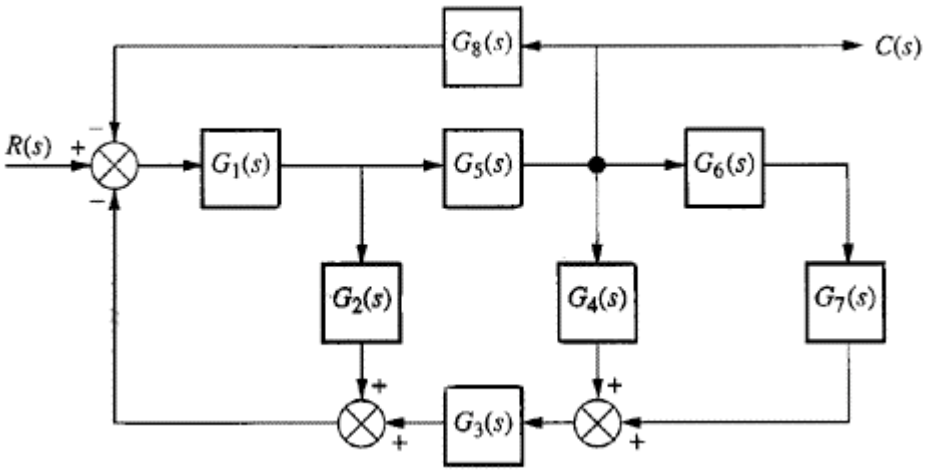

Reduce the following bock diagram to a single block, T(s) = C(s) / R(s).

2.

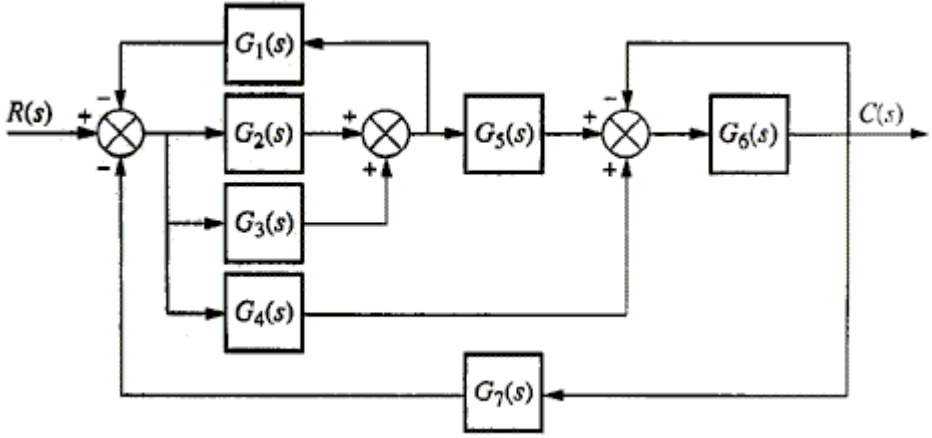

Reduce the following bock diagram to a single block, T(s) = C(s) / R(s).

Time Response

3. Find the transfer function of a second-order system that yields a 12.3% overshoot and a settling time of 1 second.

4.

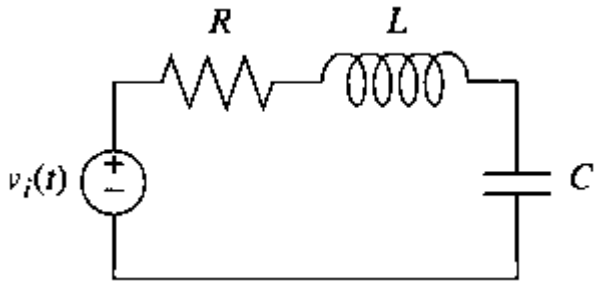

Given the circuit:

where $C = 10\ \mu F$, find R and L to yield 15% overshoot with a settling time of 2 ms for the capacitor voltage. The input, $v(t)$ is a unit step.